G2-M4-Lesson 8

Solve vertically. Draw and bundle place value disks on the place value chart.

1.

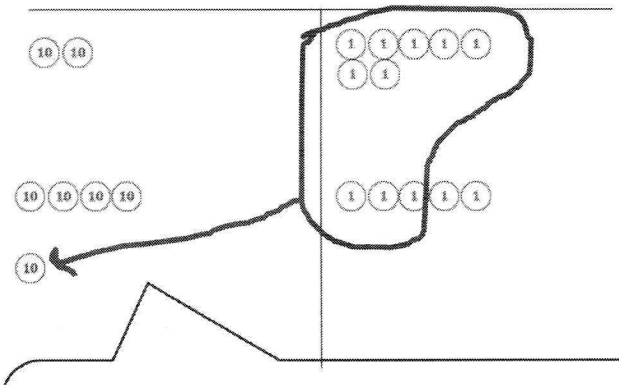

$27 + 45 = 72$

$$\begin{array}{r} 2\ 7 \\ +\ 4\ 5 \\ \hline 7\ 2 \end{array}$$

I show each step I make with the place value disks vertically using new groups below.

I draw place value disks to show each addend. 7 ones plus 5 ones is 12 ones, or 1 ten 2 ones. I bundle 10 ones to make 1 ten. Now I just add the tens. 2 tens plus 4 tens plus 1 more ten is 7 tens. So 27 plus 45 is 72.

2.

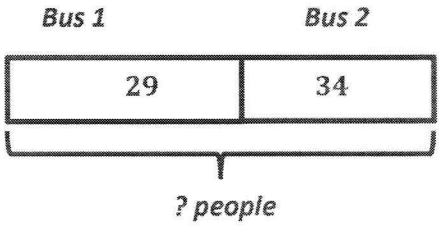

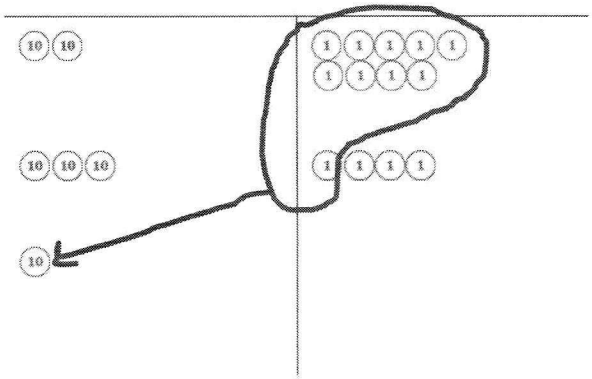

Santiago counted the number of people on two buses. Bus 1 had 29 people, and bus 2 had 34 people. How many people were on the two buses?

$$\begin{array}{r} 2\ 9 \\ +\ 3\ 4 \\ \hline 6\ 3 \end{array}$$

63 people were on the two buses.

©2015 Great Minds. eureka-math.org
G2-M1-HWH-1.3.0-07.2015